Name: _____ Date: _____

# More or Less - Ice Cream

Circle the cone with **MORE** scoops. Color the one with **LESS**.

1 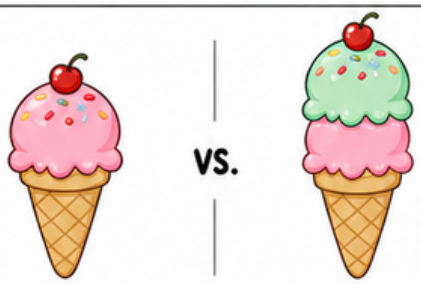


2 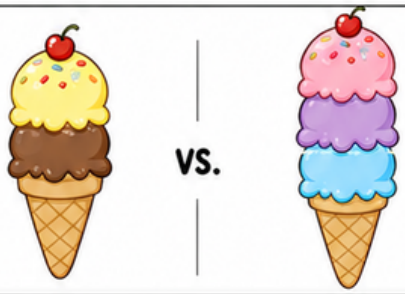


3 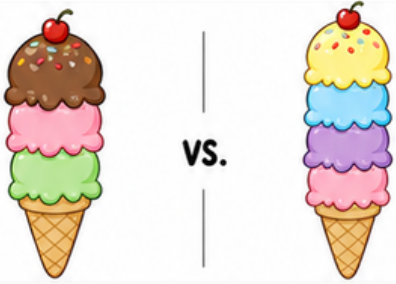


4 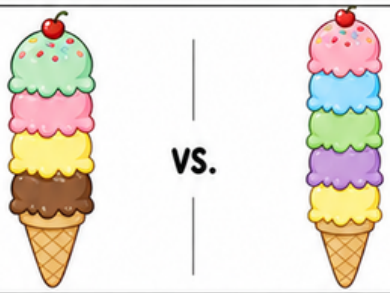


5 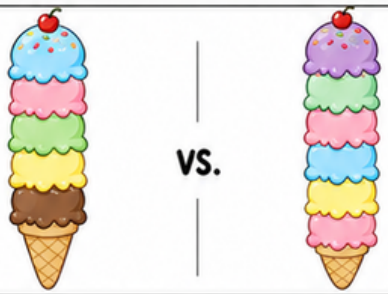


6 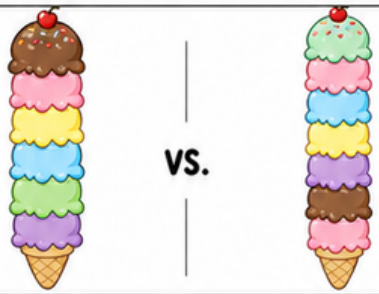


7 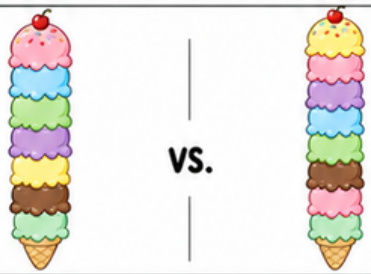


8 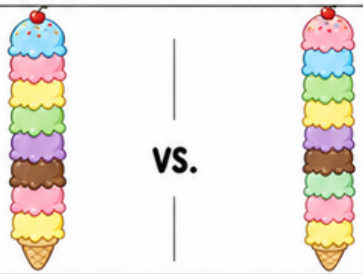


9 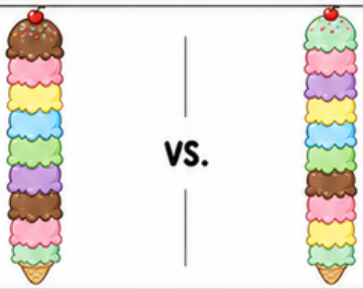


10 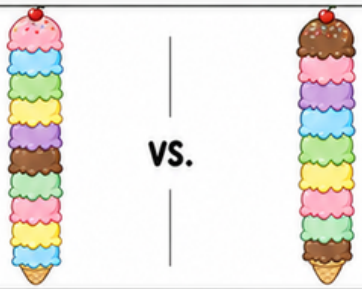

Name: _____ Date: _____

# More or Less - Eggs

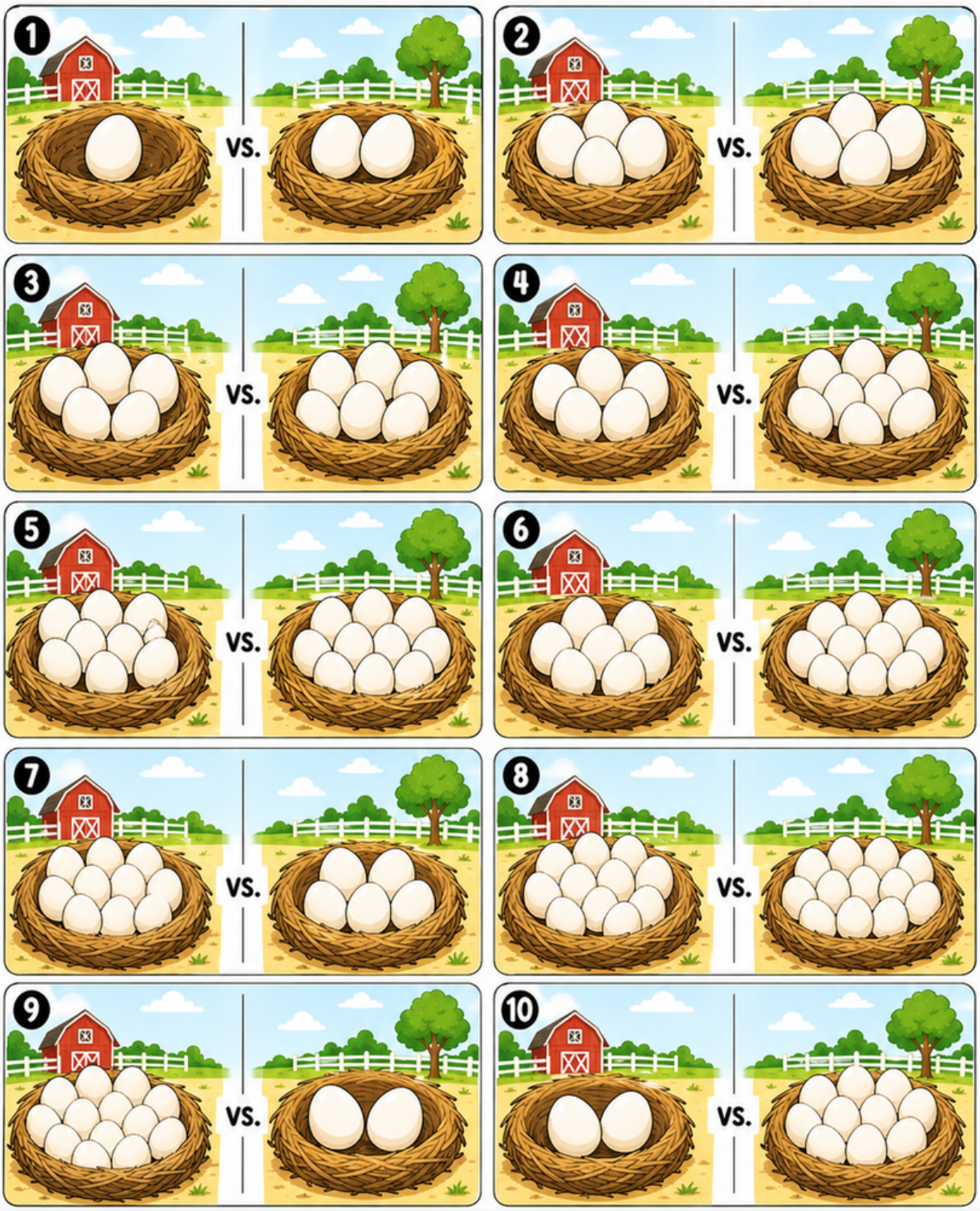

Circle the nest with **MORE** eggs. Color the nest with **LESS** eggs.

>> Preschool Worksheets

Name: _____ Date: _____

# More or Less – Apple Trees

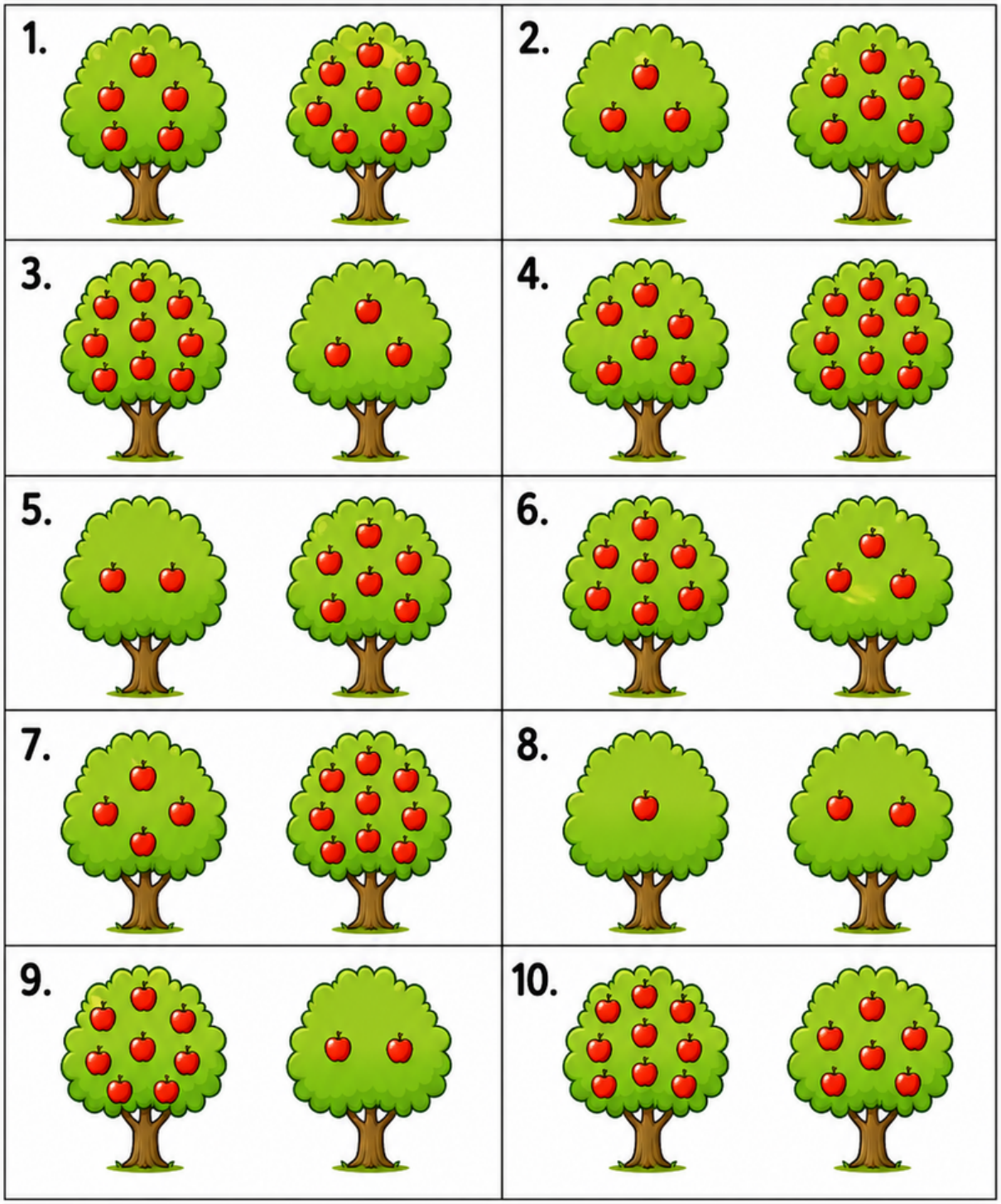

Circle the tree with MORE apples. Color the tree with LESS apples.

Name: _____ Date: _____

# More or Less – Balloons

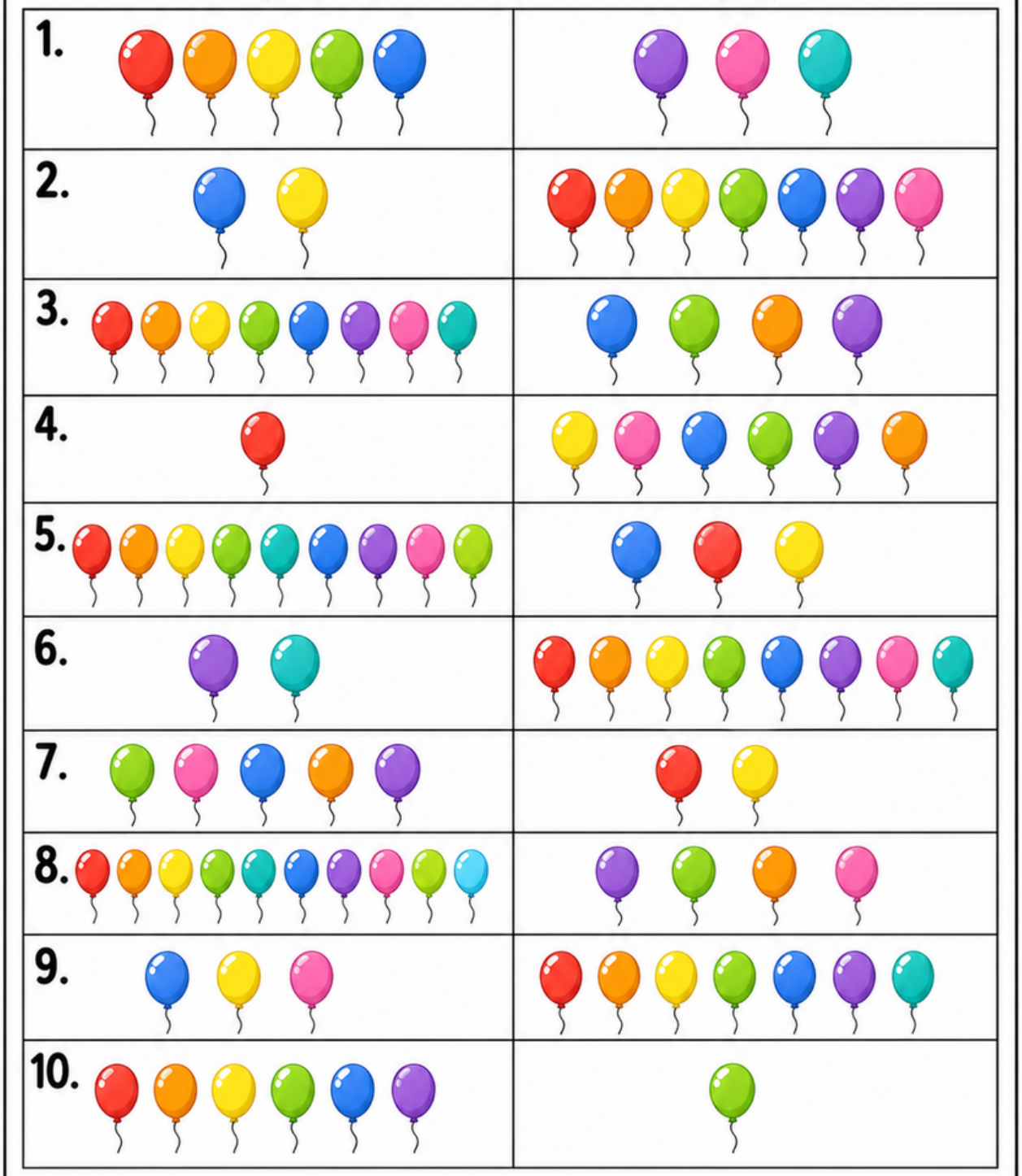

Circle the group with MORE balloons. Color the group with LESS.

Name: _____ Date: _____

# More or Less – Butterflies

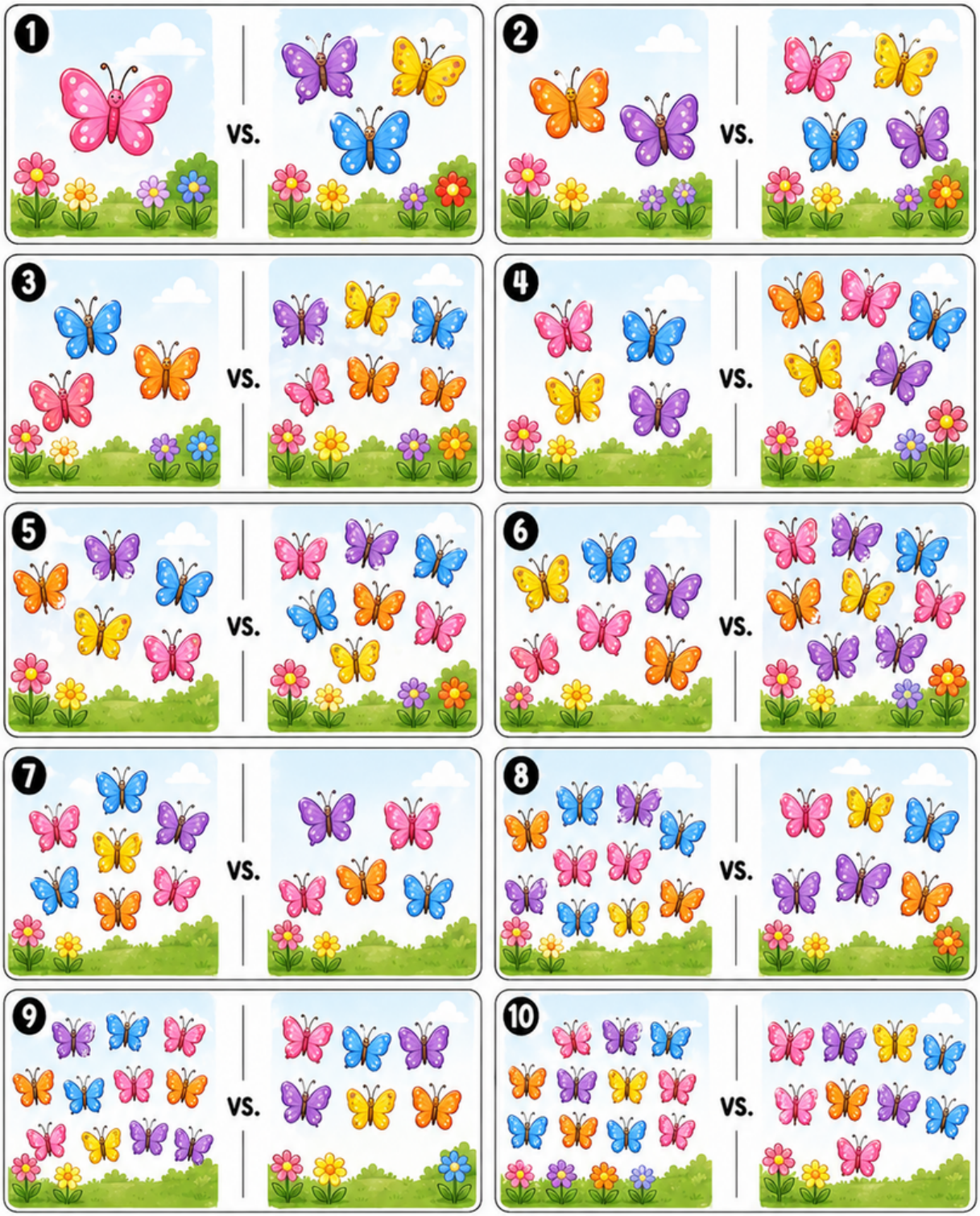

Circle the group with **MORE** butterflies. Color the group with **LESS**.

Name: _____ Date: _____

# More or Less – Cars

Tick the side with MORE cars. Cross the side with LESS.

1.
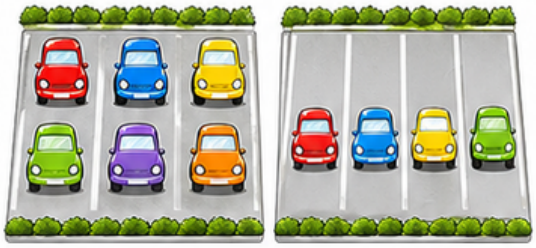

2.
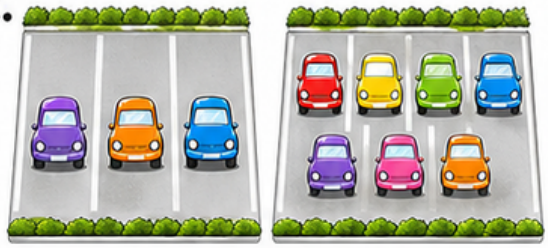

3.
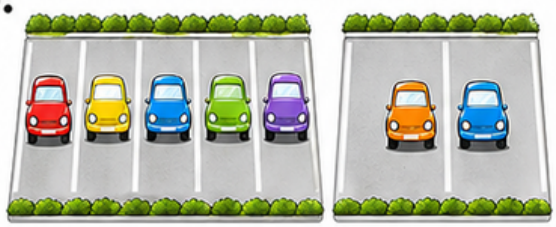

4.
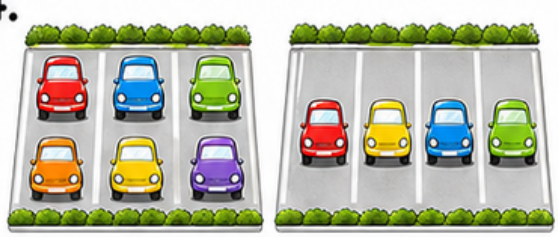

5.
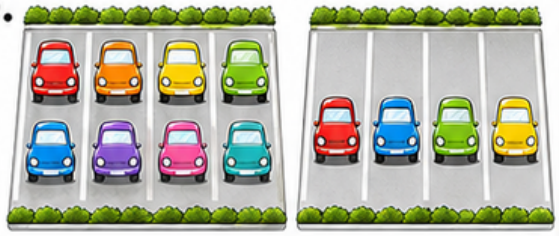

6.
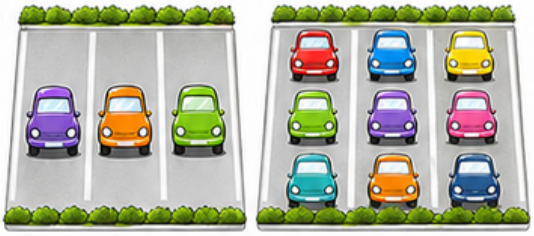

7.
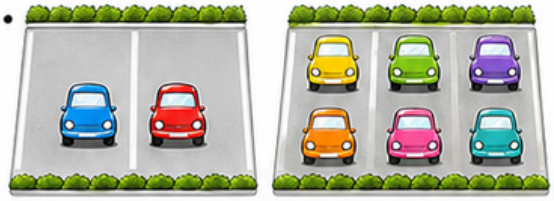

8.
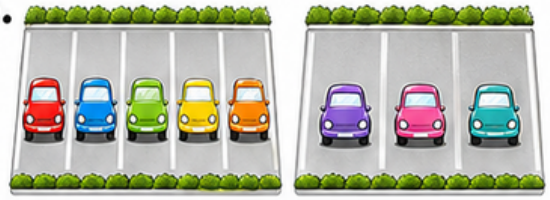

9.
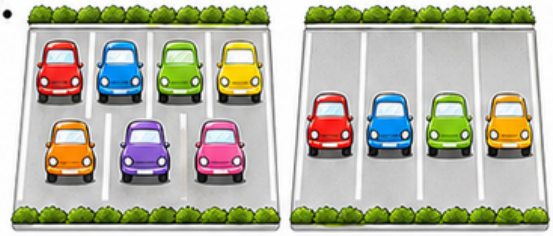

10.
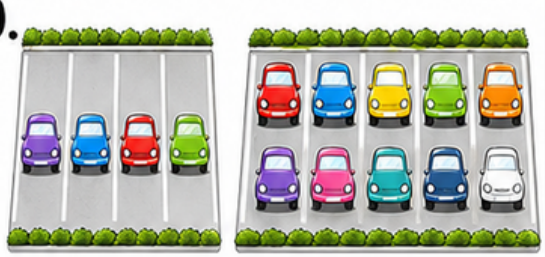

Name: _____ Date: _____

# More or Less – Donuts

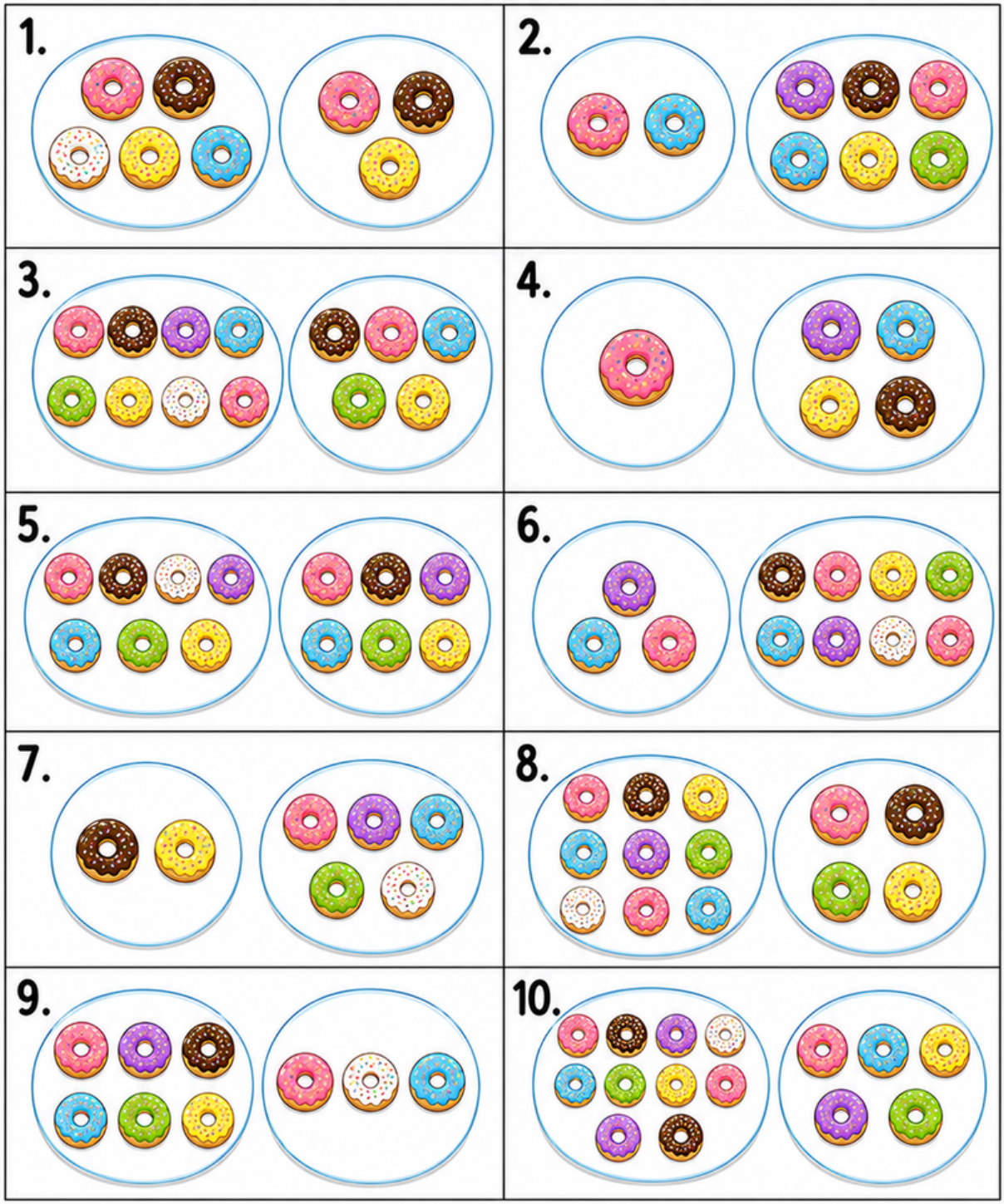

Circle the plate with MORE donuts. Color the plate with LESS.

Name: _____ Date: _____

# More or Less – Frogs

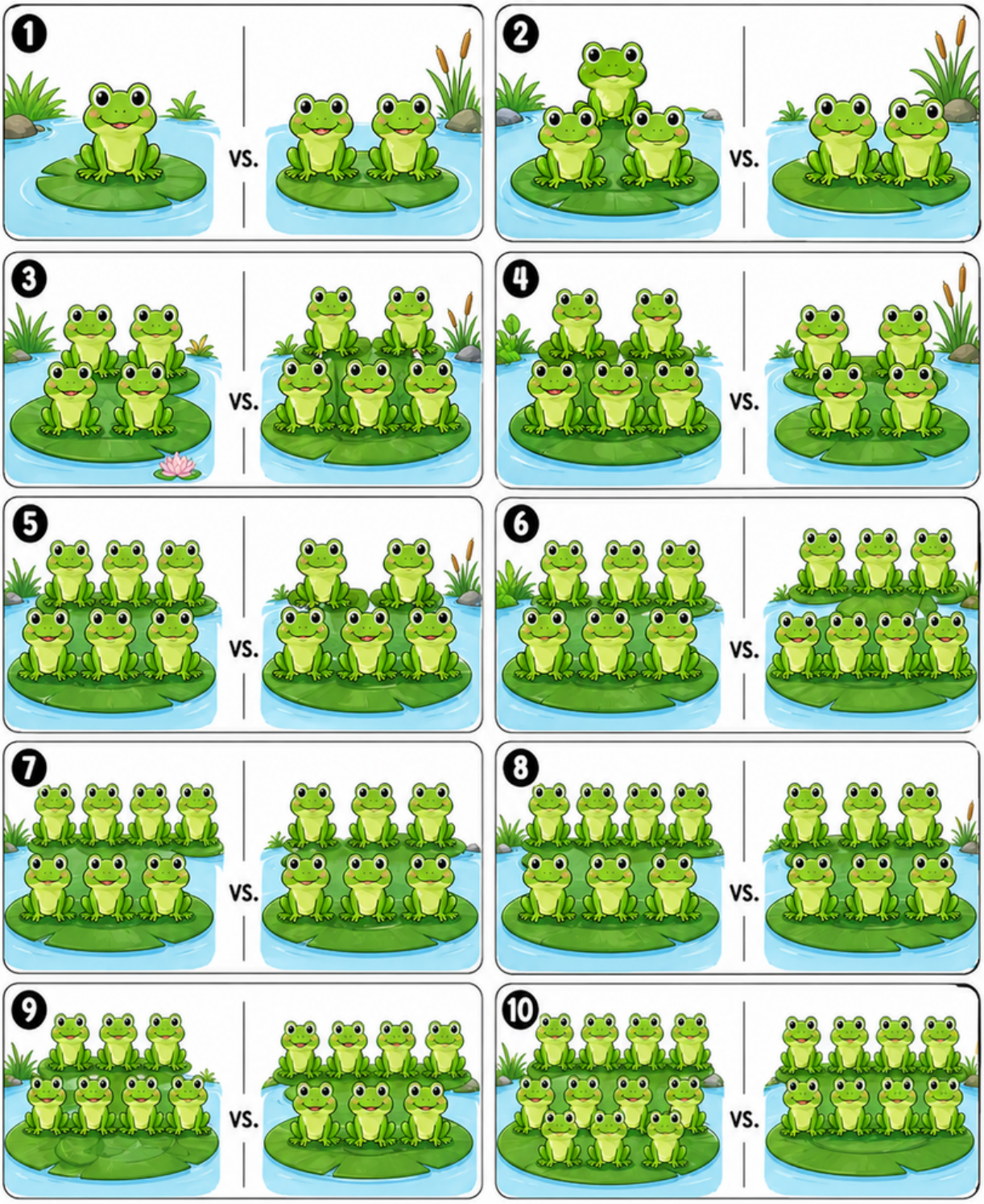

Circle the group with **MORE** frogs. Color the group with **LESS**.

Name: _____ Date: _____

# More or Less – Animals & Honey

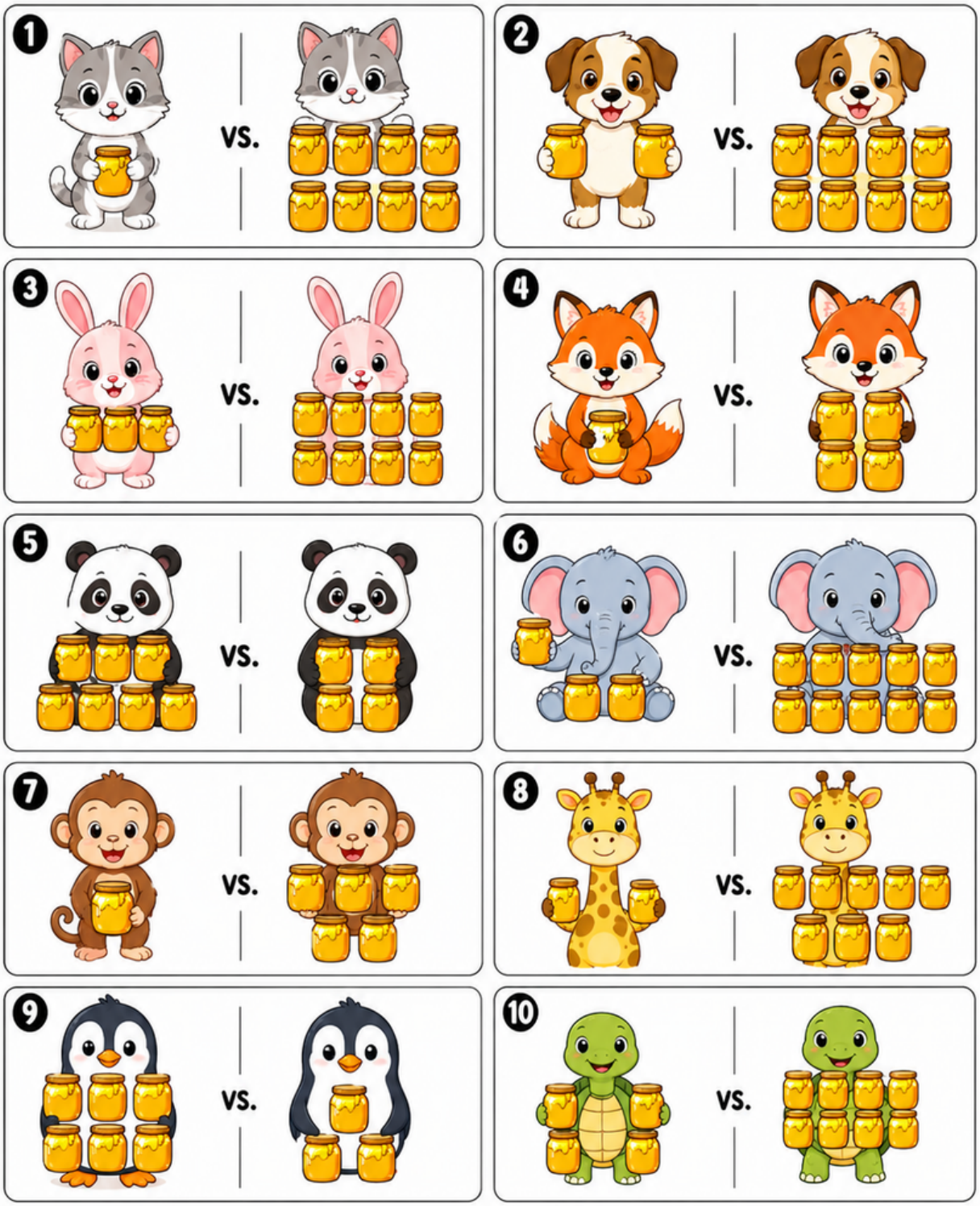

Circle the group with **MORE** honey jars. Color the group with **LESS**.

Name: _____ Date: _____

# More or Less – Fish Bowls

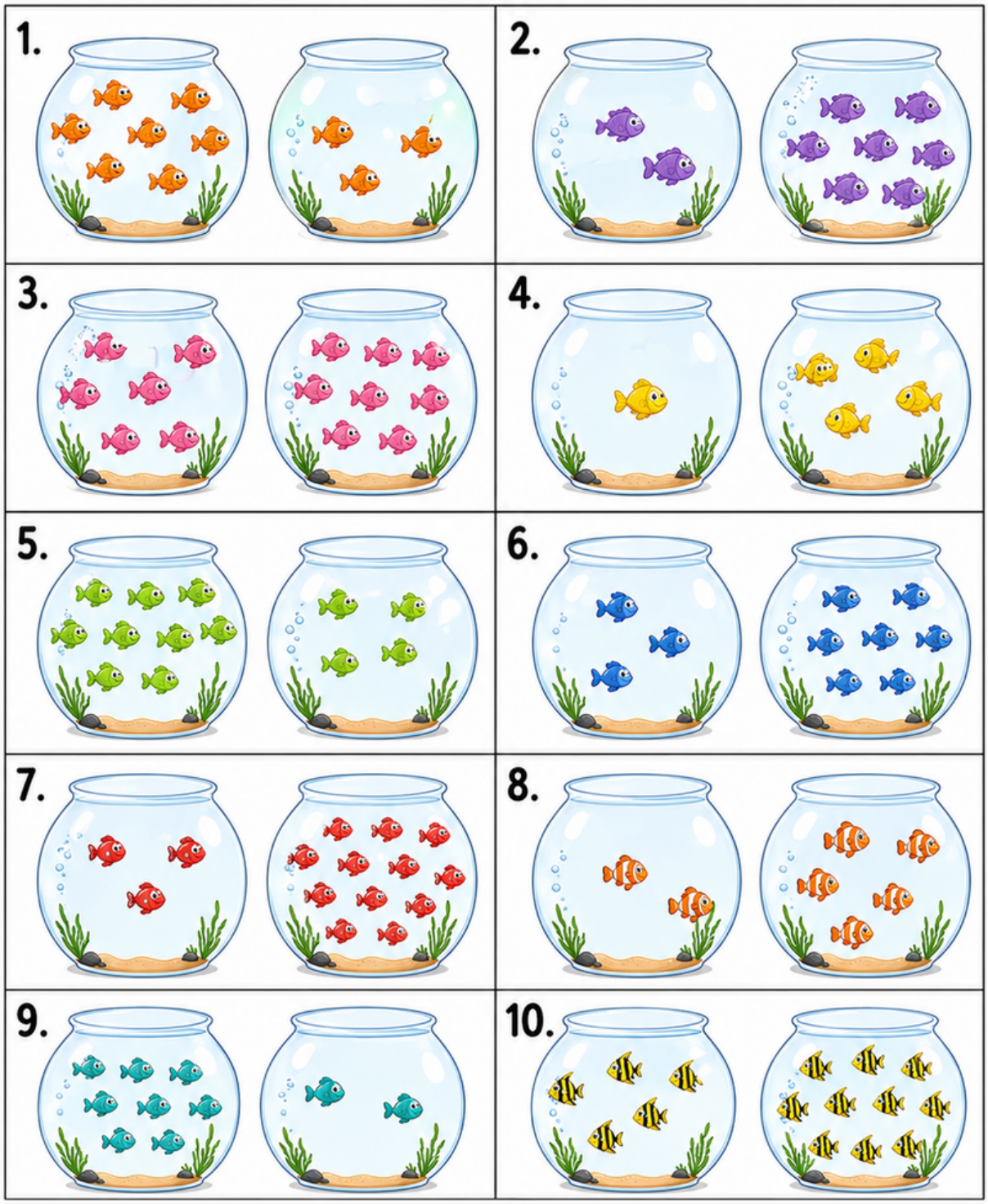

Circle the bowl with MORE fish. Tick the bowl with LESS.

>> Preschool Worksheets